EXAM PAPERS PRACTICE

Boost your performance and confidence with these topic-based exam questions

Practice questions created by actual examiners and assessment experts

Detailed mark scheme

Suitable for all boards

Designed to test your ability and thoroughly prepare you

Level: CIE IGCSE Geography
Subject: Geography
Topic: IGCSE Geography
Type: Topic Question

2002 XVIII 1583

Geography CIE IGCSE
To be used for all exam preparation for 2025+

GEOGRAPHY IGCSE

Key skills

Paper 1

Question 1

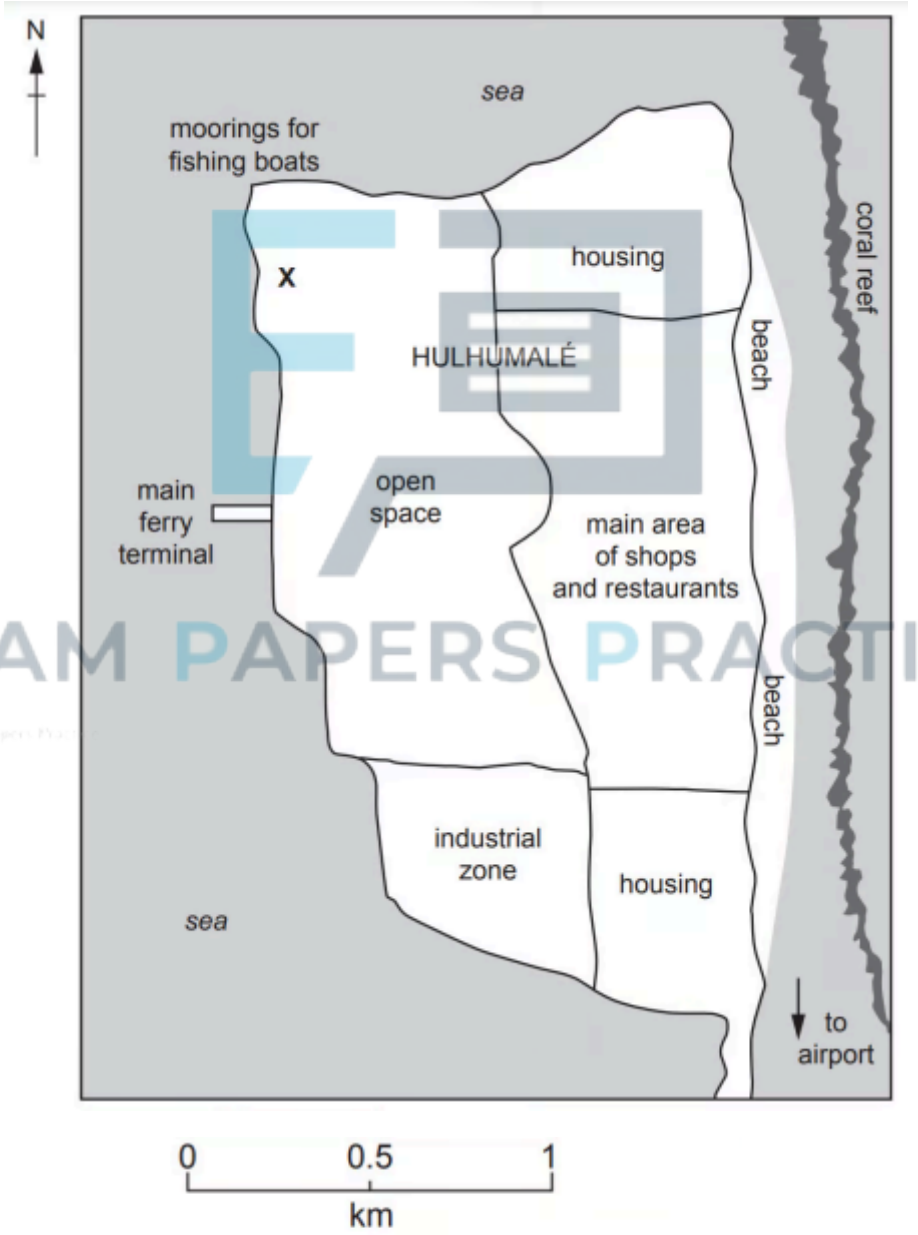

Fig. 5.2

Study Fig. 5.2, a map of Hulhumalé, an island in the Maldives, and Fig. 5.3 which shows a new hotel being built. The new hotel is located at X in Fig. 5.2.

EXAM PAPERS PRACTICE

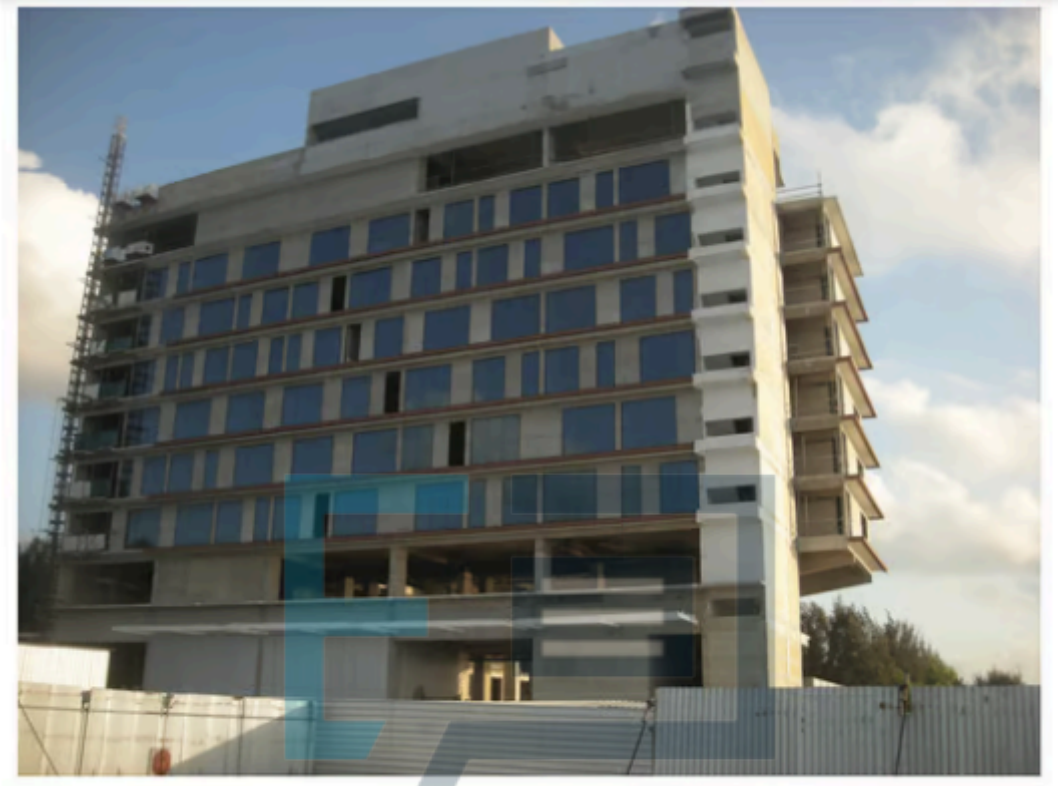

Figure 5.3

EXAM PAPERS PRACTICE

(i) To what extent is **X** an ideal location for a new hotel?
Give reasons for your answer.

[3]

(ii) Suggest reasons why many people who live on Hulhumalé may **not** agree with the building of the new hotel.

[5]

[8 marks]

Question 2

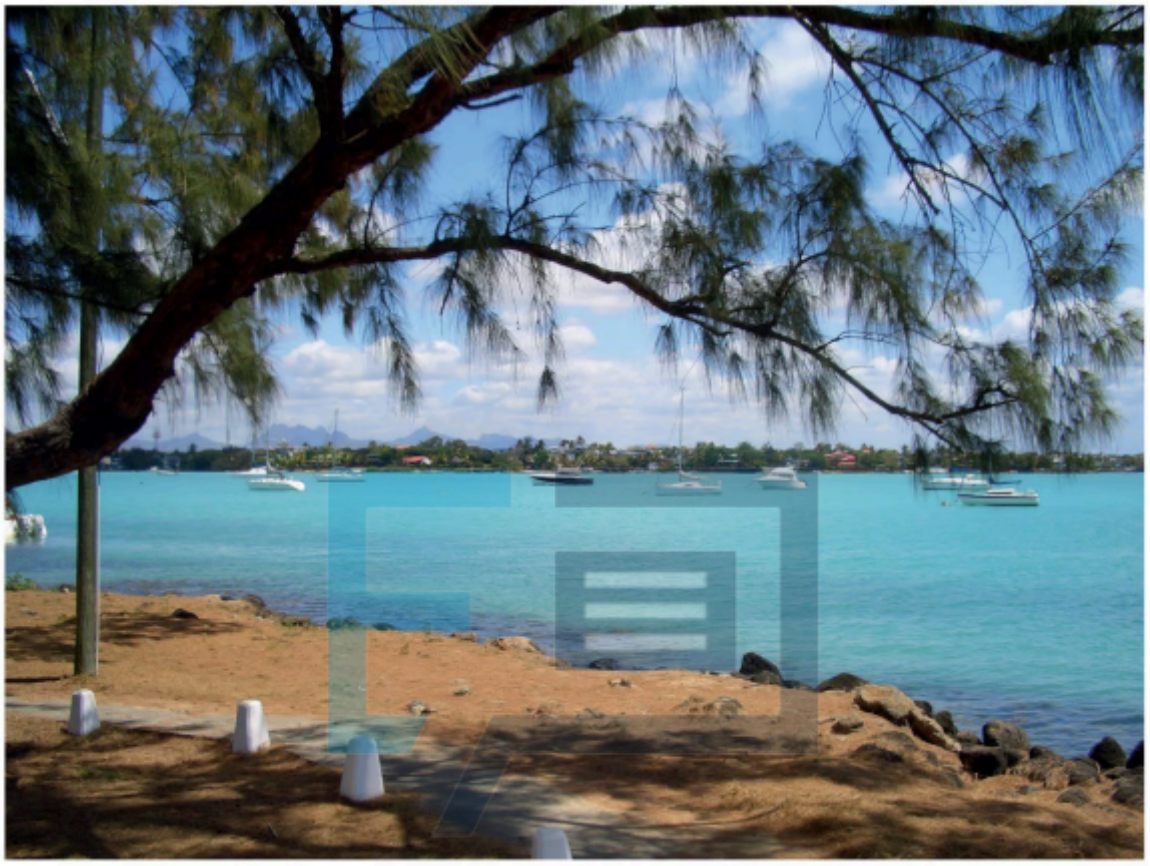

Fig 5.2

Study Figs. 5.2 and 5.3, which are photographs that were taken in GrandBaie, Mauritius.

EXAM PAPERS PRACTICE

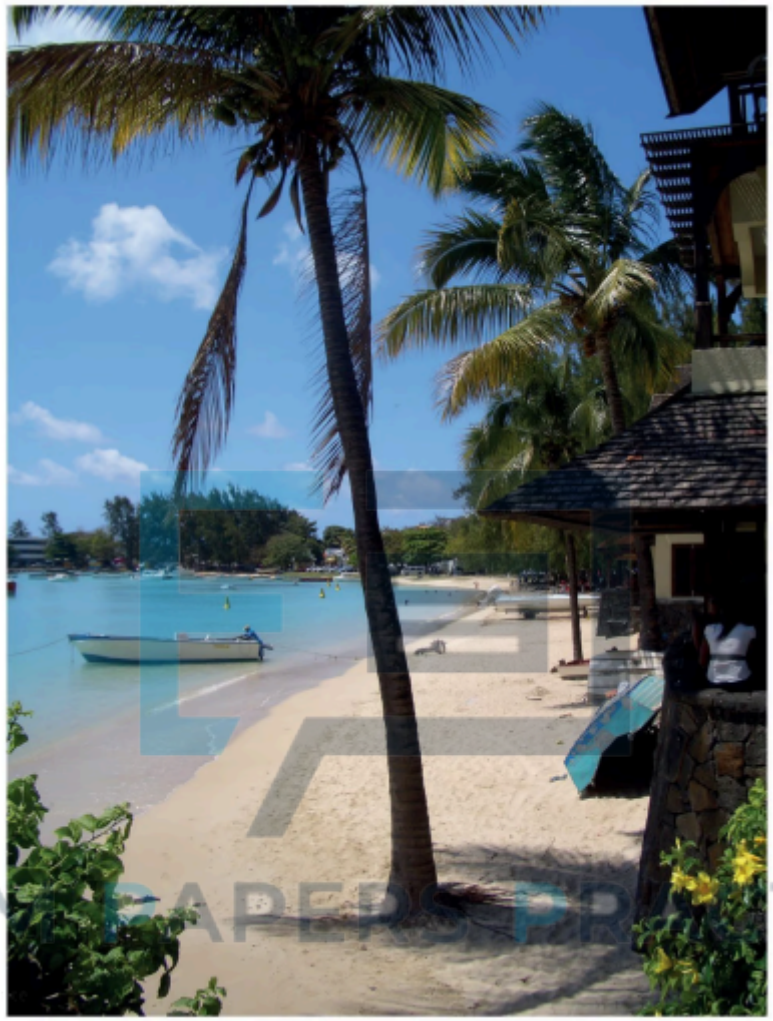

Fig 5.3

(i) Using evidence from Figs. 5.2 and 5.3 only, describe the natural attractions of Grand Baie for tourists.

[3]

(ii) Suggest how tourism in Grand Baie may have negative impacts on local people and the natural environment.

[5]

[8 marks]

Question 3

Study Fig. 6.2, which is an advert for a tourist resort in the Silvassa Forest Region in India (an LEDC).

Fig 6.2

(i) State three different types of job which are likely to have been created by tourism in the Silvassa Forest region.

1 .....

2 .....

3 .....

[3]

(ii) Explain how the local natural environment may be at risk from tourist resorts such as the one shown in Fig. 6.2.

[5]

[8 marks]

Question 4

Study Fig. 5.3, which shows an island in the Indian Ocean before and after the construction of tourist facilities.

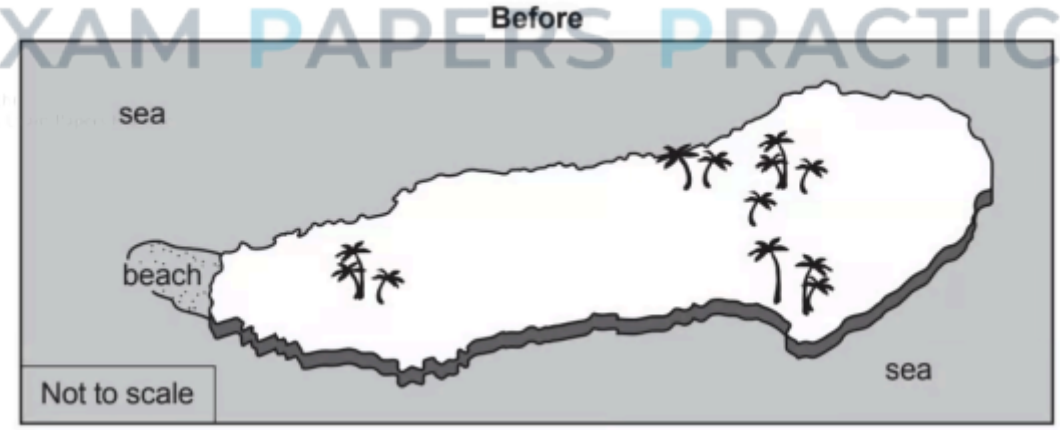

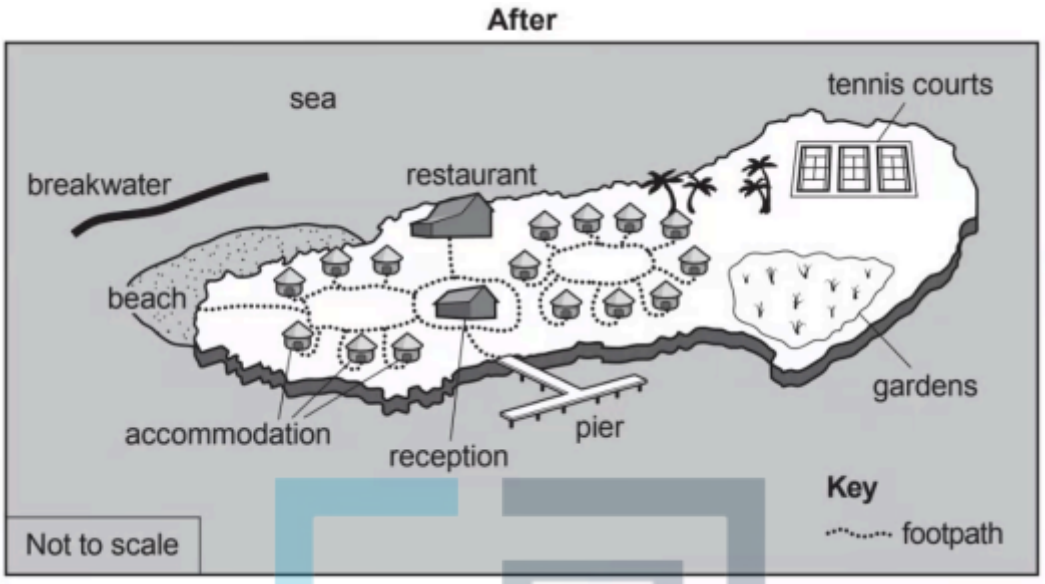

Fig. 5.3

(i) Using Fig. 5.3 only, identify three changes on the island as a result of the construction of the tourist facilities. [3]

(ii) Suggest how the local natural environment of the island shown in Fig. 5.3 may be at risk from tourism. [5]

[8 marks]

EXAM PAPERS PRACTICE

Question 5

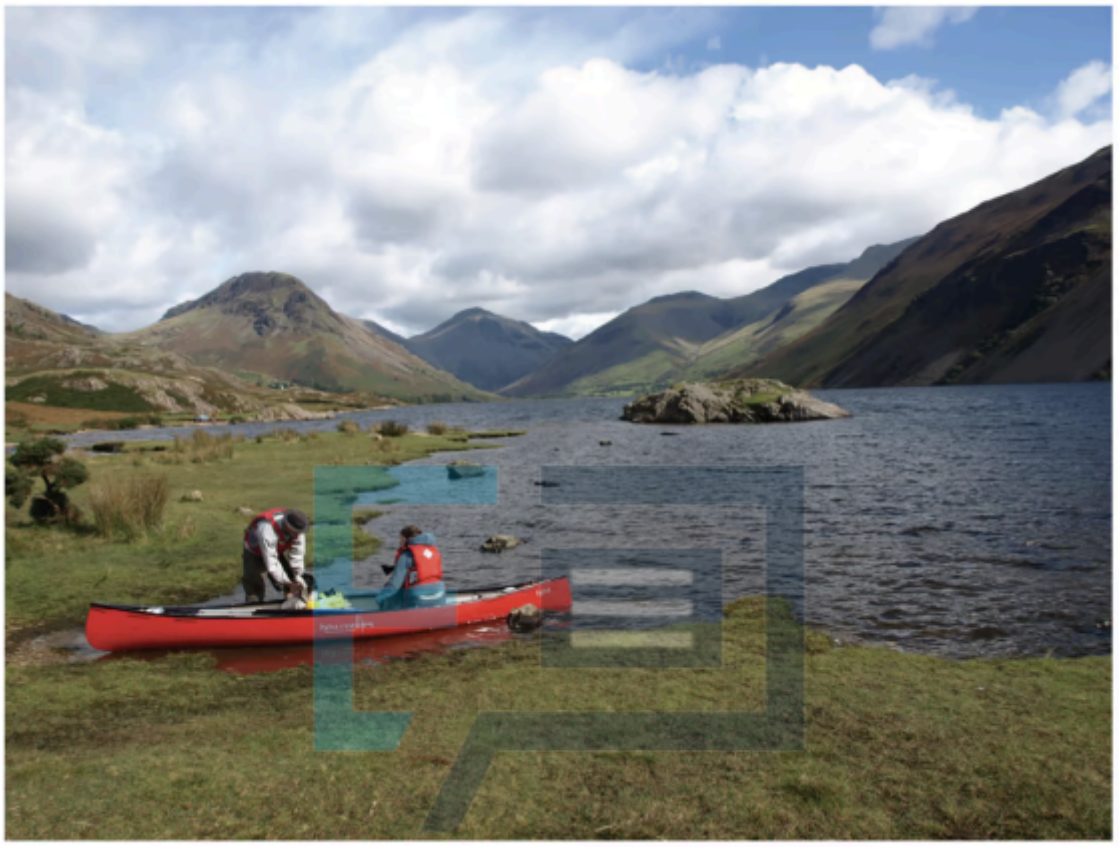

Fig. 6.2

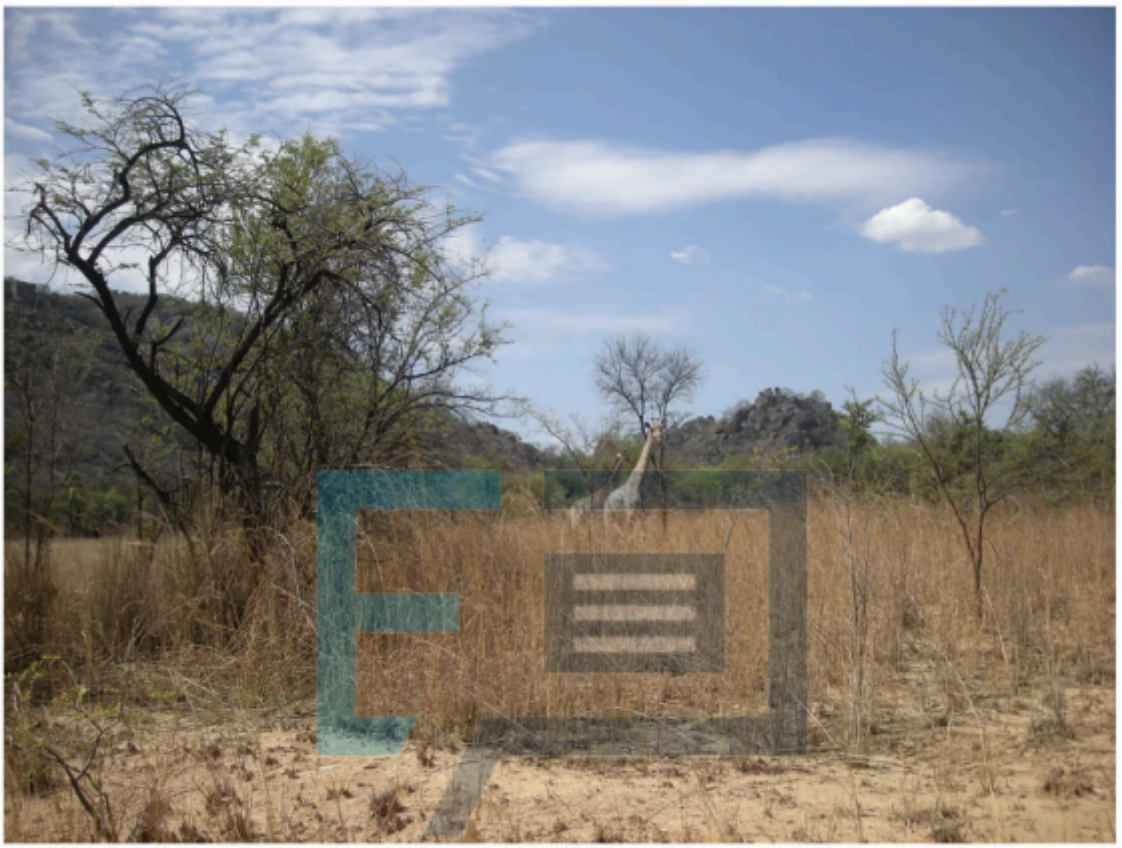

Fig. 6.3

Study Figs. 6.2 and 6.3 (Insert), which are photographs taken in national parks.

EXAM PAPERS PRACTICE

Copyright
© 2022 Exam Papers Practice

EXAM PAPERS PRACTICE

Fig. 6.2 was taken in the Lake District National Park in the UK.

Fig. 6.3 was taken in the Matopos National Park in Zimbabwe.

(i) Describe the natural attractions of the Lake District and Matopos National Parks which are shown in Figs. 6.2 and 6.3.

Fig. 6.2 .....

Fig. 6.3 .....

[3]

(ii) Explain how national parks, such as those in Figs. 6.2 and 6.3, manage tourism.

[5]

[8 marks]

Paper 2

Question 1

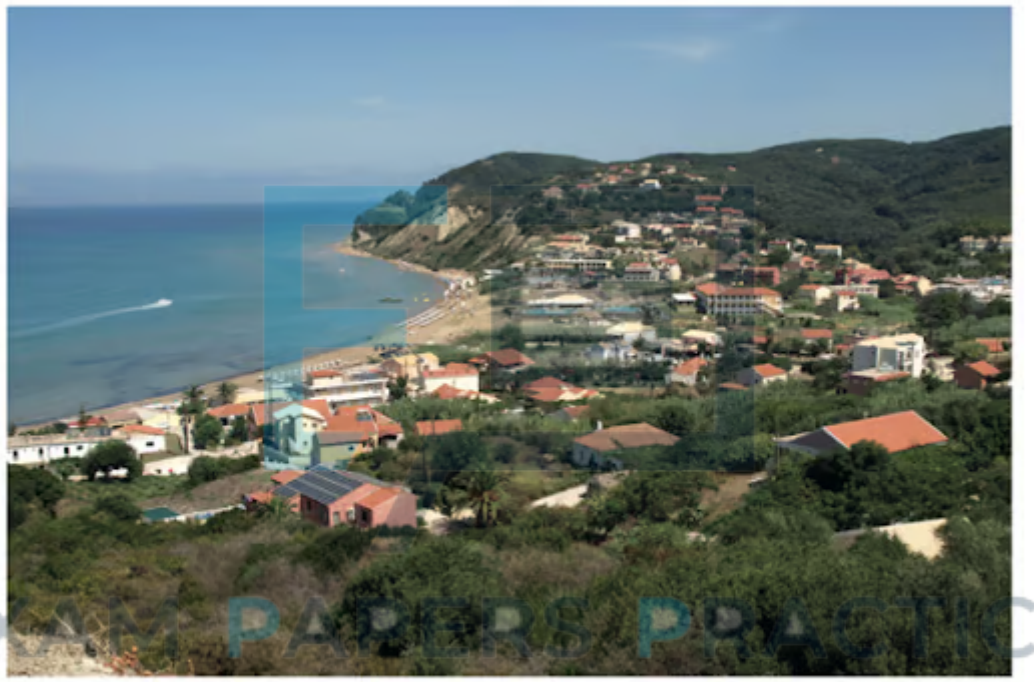

Study Fig.1.1 and 1.2 which are photographs taken in Corfu.

EXAM PAPERS PRACTICE

Fig 1.1

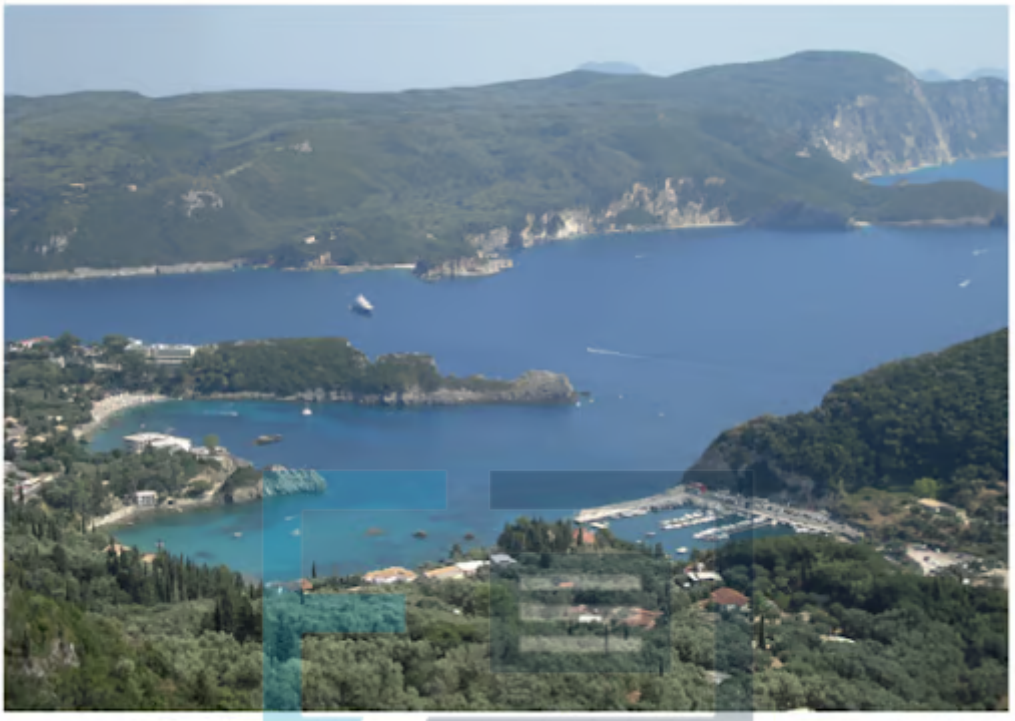

Fig 1.2

Using Fig.1.1 and 1.2 only, suggest human and physical (natural)features that attract tourists to Corfu.

[4 marks]

EXAM PAPERS PRACTICE

Question 2

Describe the positive and negative environmental impacts of tourism

[4 marks]

Question 3

Suggest advantages of tourism for people living in South Africa.

[4 marks]

EXAM PAPERS PRACTICE

EXAM PAPERS PRACTICE

Copyright
© 2022 Exam Papers Practice